NAME | **DATE**

Tangram Polygons with Two Pieces

Use 2 pieces to build each shape.

square	**rectangle**	**triangle**
trapezoid	**trapezoid**	**parallelogram**