Name: _____ Date: _____

Classify Quadrilaterals Worksheet

Classify (name) the quadrilaterals.

1 a. 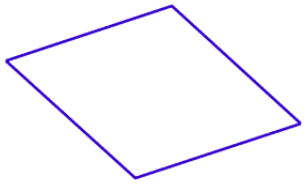	**1 b.** 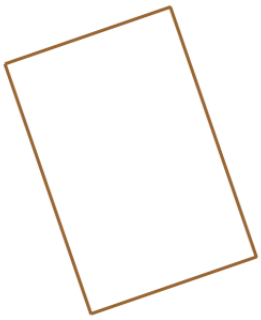
2 a. 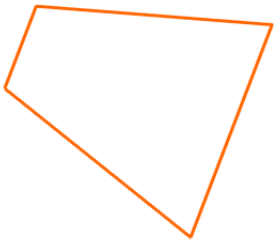	**2 b.** 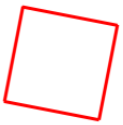
3 a. 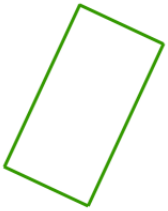	**3 b.** 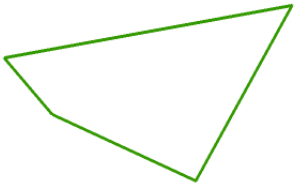
4 a. 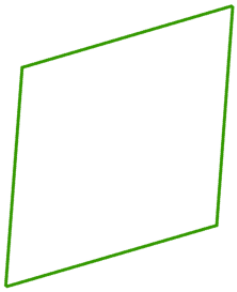	**4 b.** 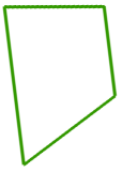

Copyright Homeschoolmath.net - **www.HomeschoolMath.net/worksheets**. *Permission to copy:* You are free to copy this worksheet to any number of students for their mathematics work. Do not distribute on websites, books, or any such material without permission.