NAME | DATE

Areas to Find

1 Label each rectangle with its dimensions and area.

a

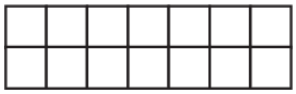

Area = _____ square units

b

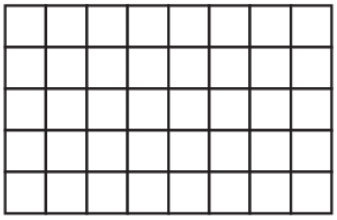

Area = _____ square units

c

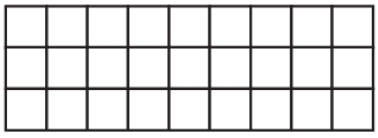

Area = _____ square units

2 Multiply.

3	7	4	10	9	4	9	5
× 4	× 4	× 5	× 5	× 5	× 6	× 9	× 5
7	12	8	5	11	13	10	7
× 7	× 10	× 2	× 8	× 9	× 7	× 15	× 4

 © The Math Learning Center | mathlearningcenter.org